THE VILLAGE
INTERNATIONAL SCHOOL
"We Nurture Dreams"

Worksheet

Grade 4 - Mathematics

Chapter 7 - Symmetry and Patterns

A. Choose the correct option.

1) Which among these is a symmetrical figure?

a) 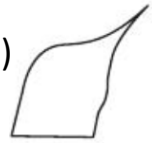
b) 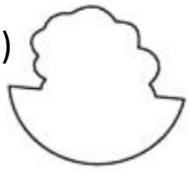
c) 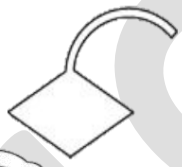
d) 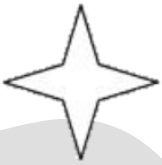

2) The reflection of the given image is 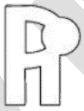

a) 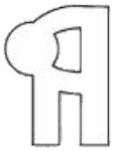
b) 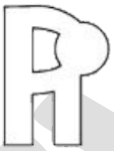
c) 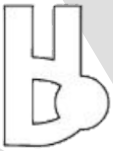
d) 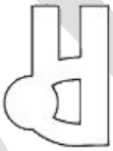

C. Answer the following questions.

1)

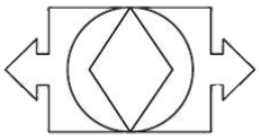

Draw the lines of symmetry for the given figure.

2)

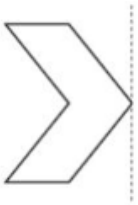

Draw the reflection of the given shape with the dotted line as a mirror line.

3)

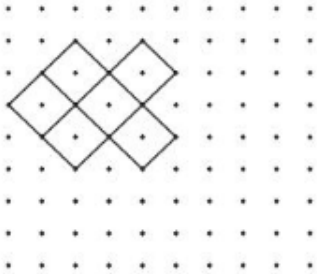

Continue the tessellation patten for two more layers and colour them.

C. Solve.

1) Find the message using the code given in the table.

18 26 14 26 20 12 12 23 (girl/boy) Message:_____

A	B	C	D	E	F	G	H	I	J	K	L	M	N	O	P	Q	R	S	T	U	V	W	X	Y	Z
26	25	24	23	22	21	20	19	18	17	16	15	14	13	12	11	10	9	8	7	6	5	4	3	2	1

TVIS

`