Worksheet

Grade 4 - Mathematics

Chapter 5 – Perimeter and Area

A. Choose the correct answers.

1) The perimeter of the shaded portion is

a. 6 units b. 10 units c. 13 units d. 17 units

2) The area of the shaded portion is

a. 2 sq. units b. 4 sq. units c. 6 sq. units d. 8 sq. units

B. Answer the questions.

1)

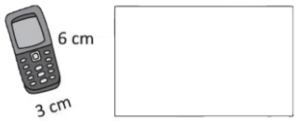

Find the perimeter

2)

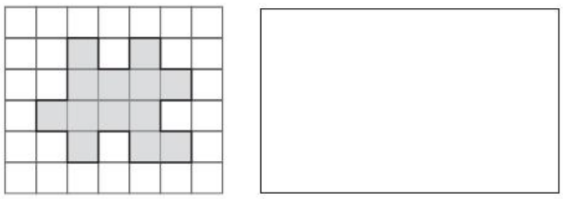

Find the area of the shaded portion if each small square is of side 1 cm.

3)

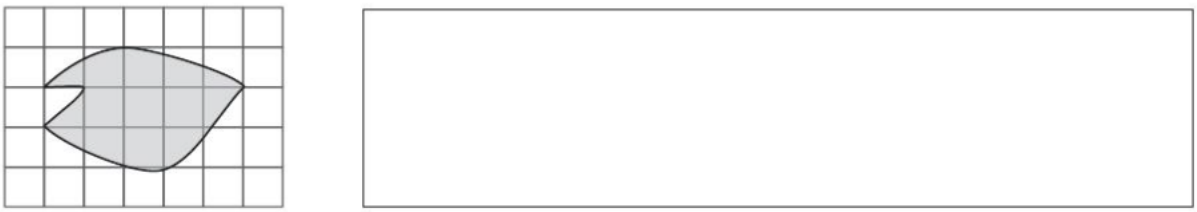

Find the area of the shaded portion by counting the square.

4)

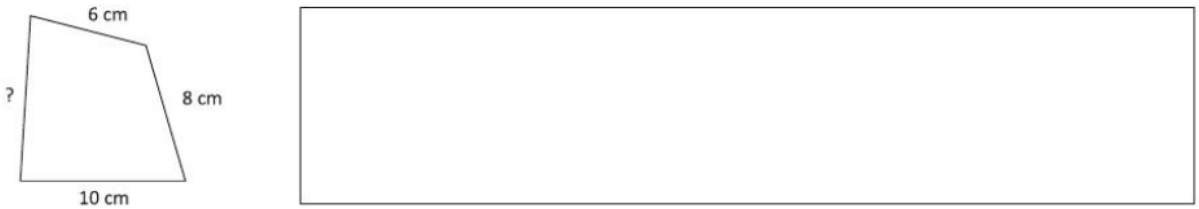

Find the missing length if the perimeter is 36 cm.

C. Solve

1. The length of a rectangular window is 1 m and its breadth is 70 cm. What is the perimeter of the window?

TVIS